Name: _____

EQUAL PARTS

Directions: Circle the shape in each row that have equal parts.

1

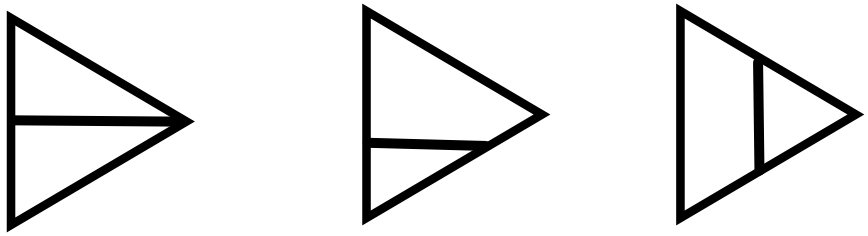

2

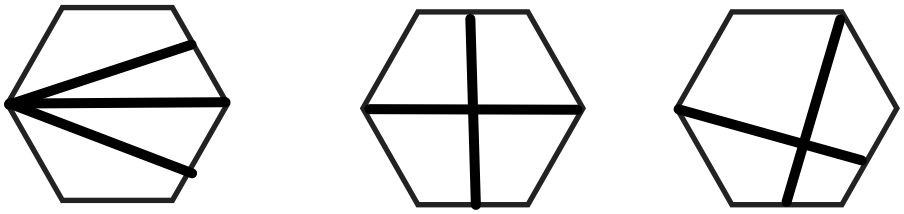

3

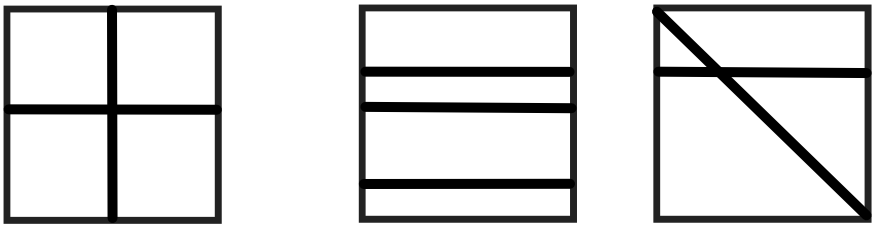

4

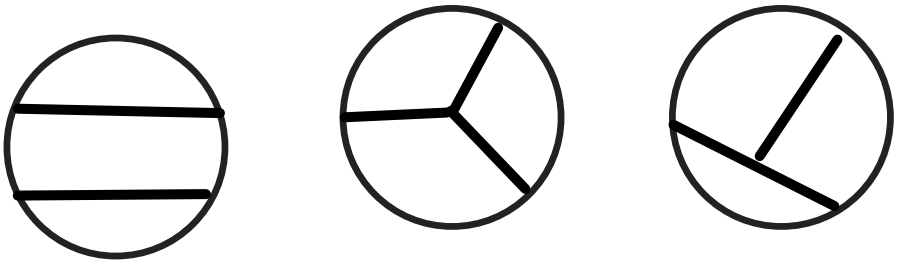

5

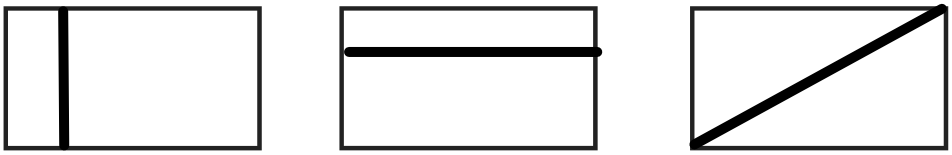

Answer Key

EQUAL PARTS

Directions: Circle the shape in each row that have equal parts.

1

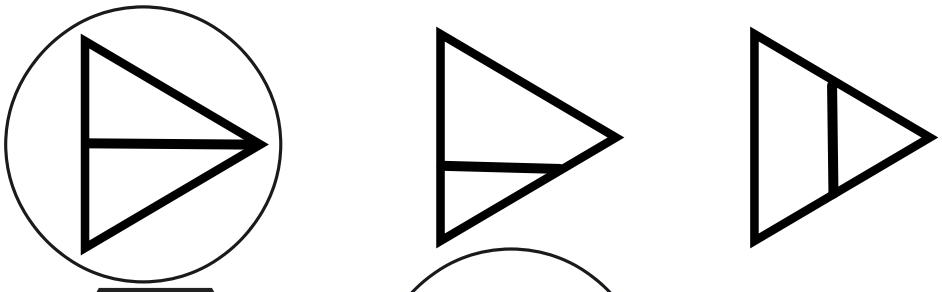

2

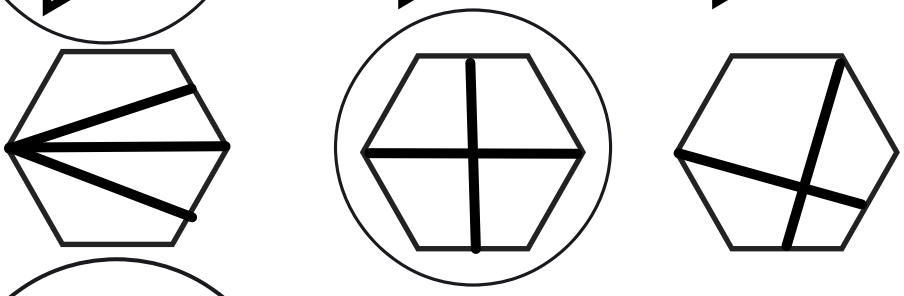

3

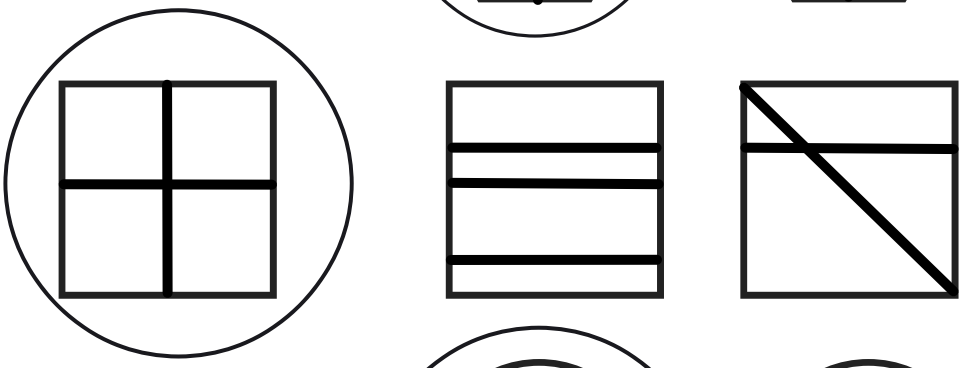

4

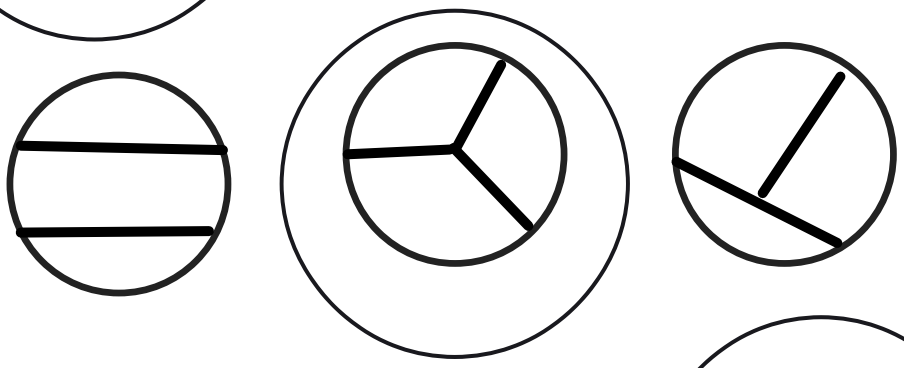

5

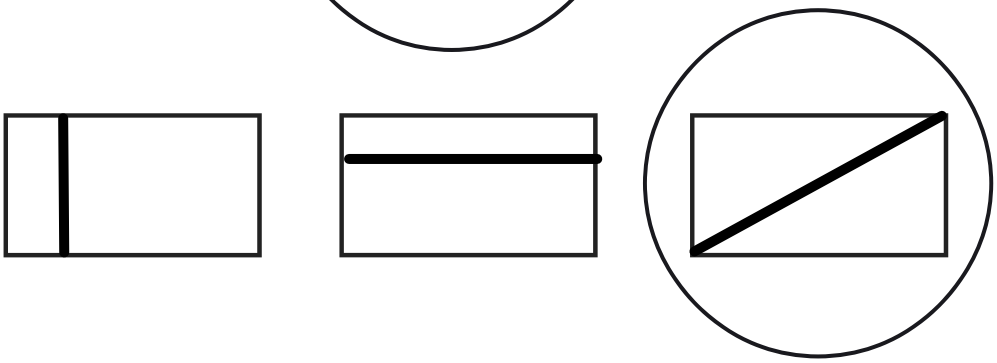