Name: _____ Date: _____

Toys World

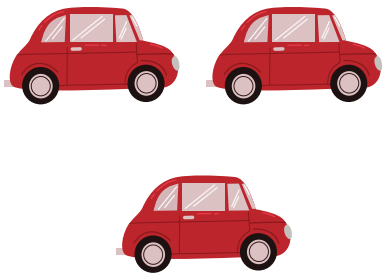

Directions: Count and add. Write the sum

2
+ 1
_____
altogether = _____

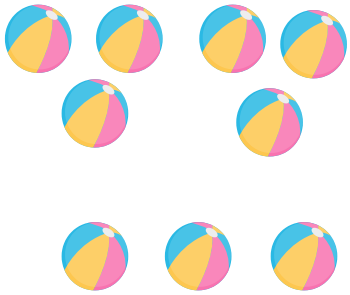

6
+ 3
_____
altogether = _____

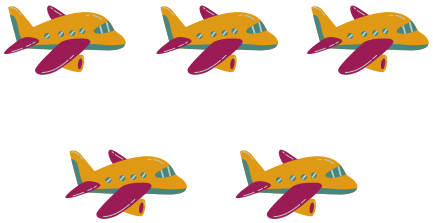

3
+ 2
_____
altogether = _____

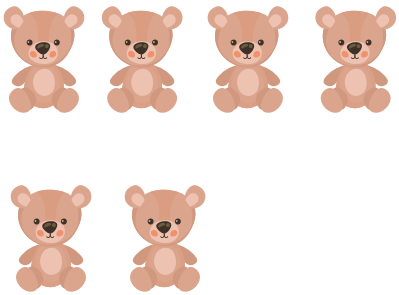

4
+ 2
_____
altogether = _____

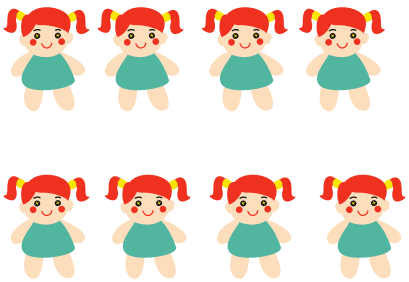

4
+ 4
_____
altogether = _____

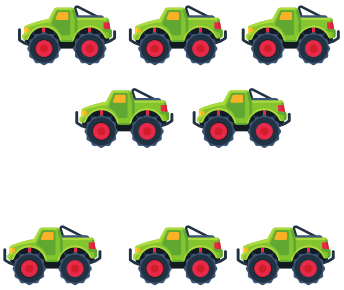

5
+ 3
_____
altogether = _____

Answer key

Toys World

Directions: Count and add. Write the sum

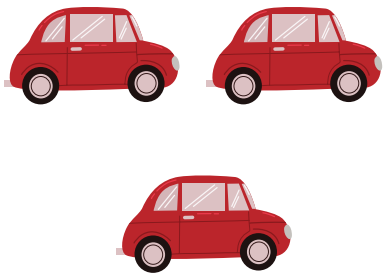

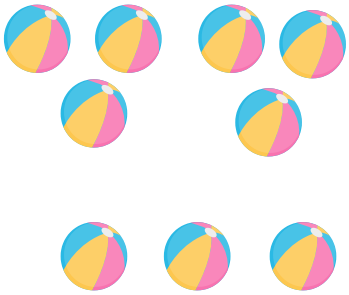

2
+ 1
3

altogether =

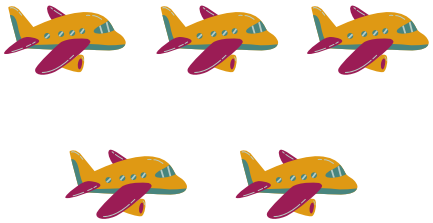

6
+ 3
9

altogether =

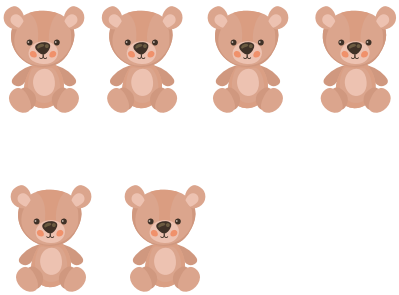

3
+ 2
5

altogether =

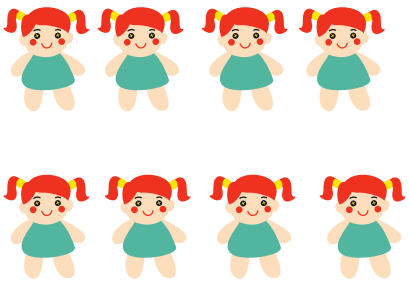

4
+ 2
6

altogether =

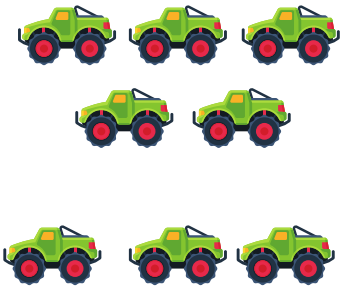

4
+ 4
8

altogether =

5
+ 3
8

altogether =