Spring Mathematics

Let's compare

Name: ..... Date: .....

Directions:
Tick (✓) the group which has MORE number of objects.

1. 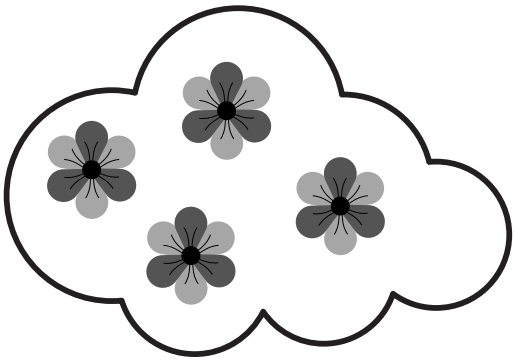 ☐ 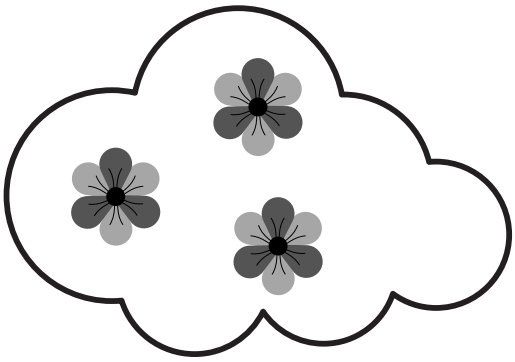 ☐

2. 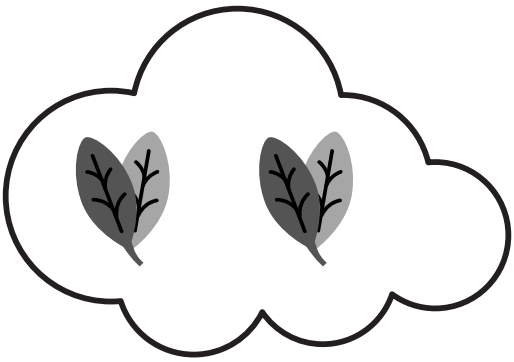 ☐ 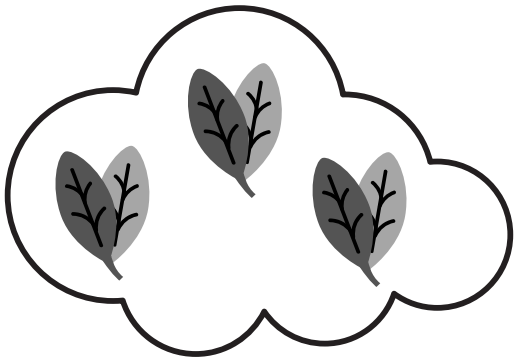 ☐

3. 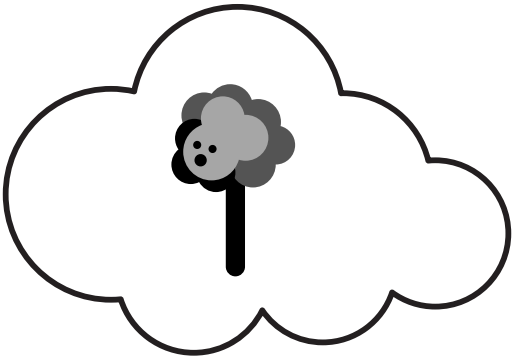 ☐ 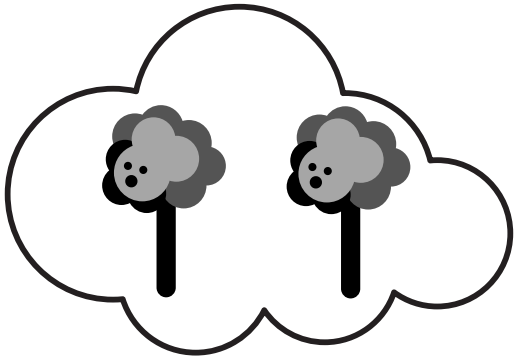 ☐

4

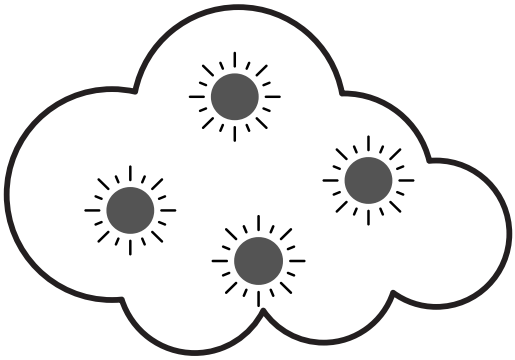

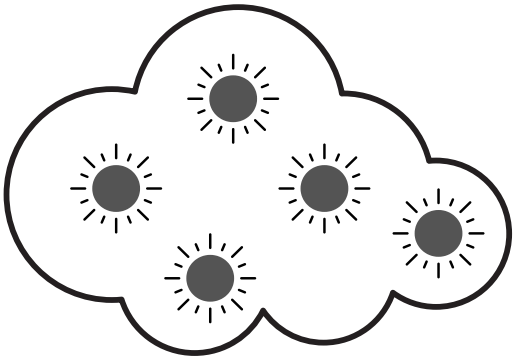

5.

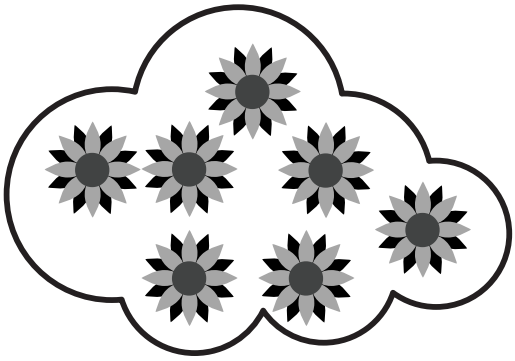

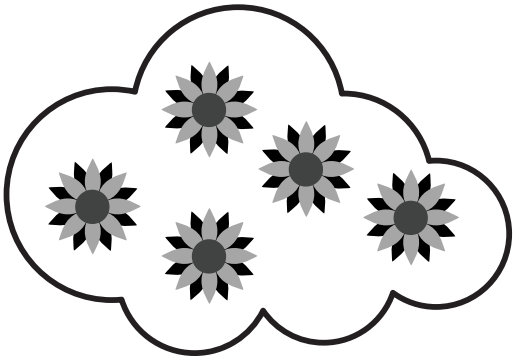

6

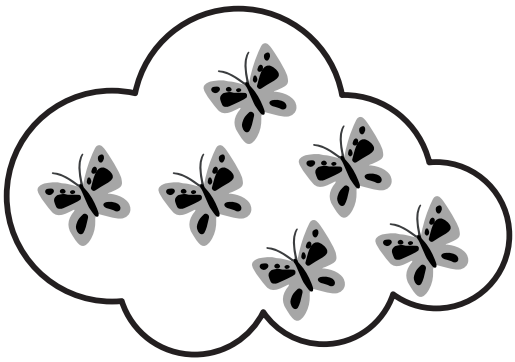

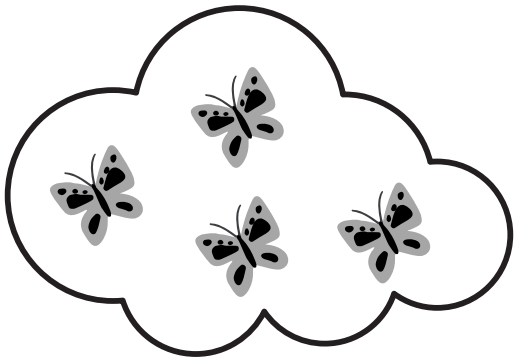

7

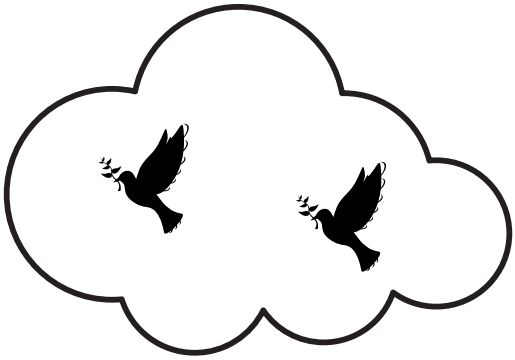

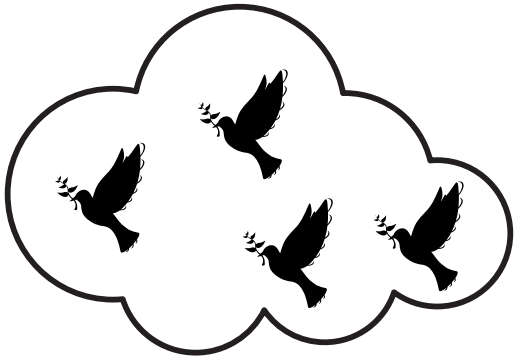

Spring Mathematics

Answer key

Directions:
Tick (✓) the group which has MORE number of objects.

1. 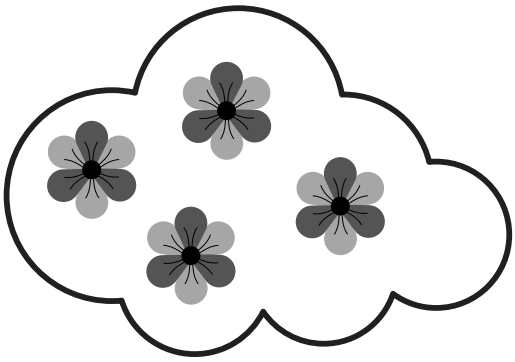 ☑ 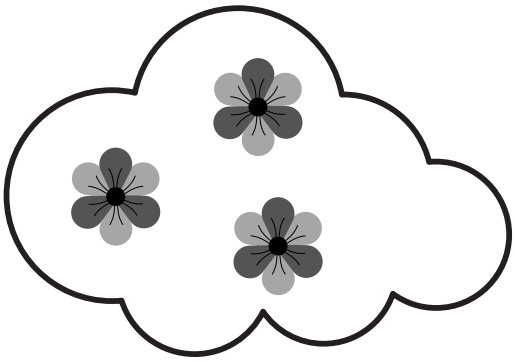 ☐

2. 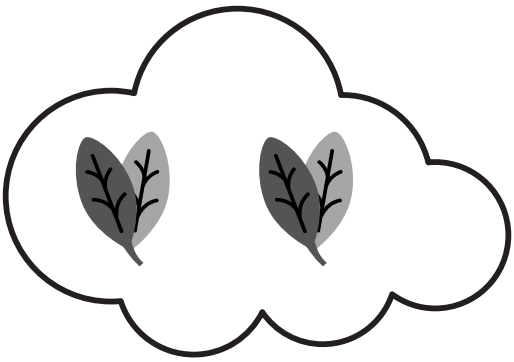 ☐ 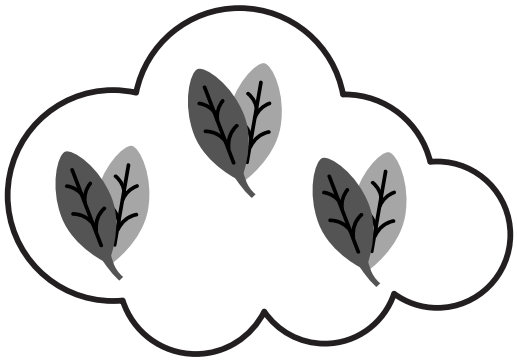 ☑

3. 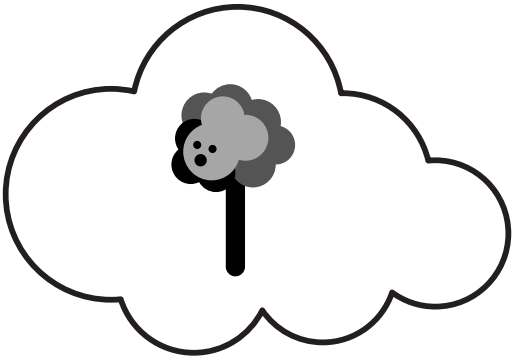 ☐ 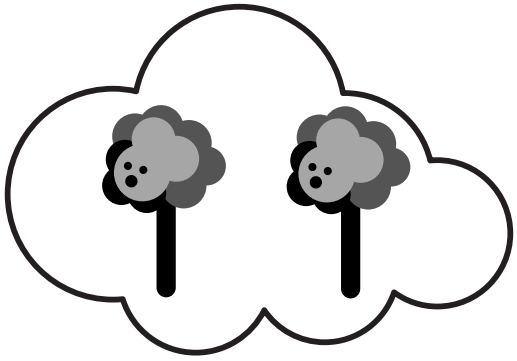 ☑

4

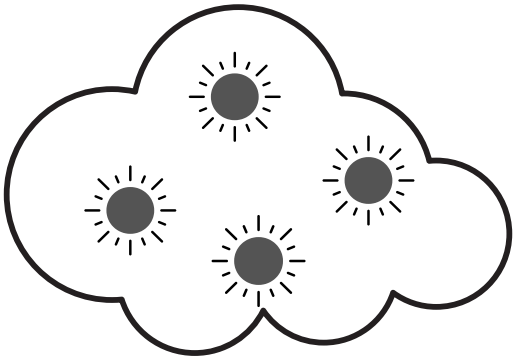

☐

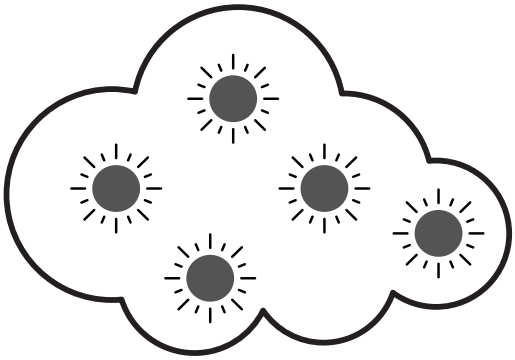

☑

5.

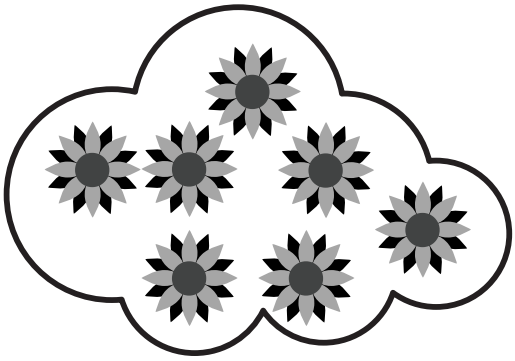

☑

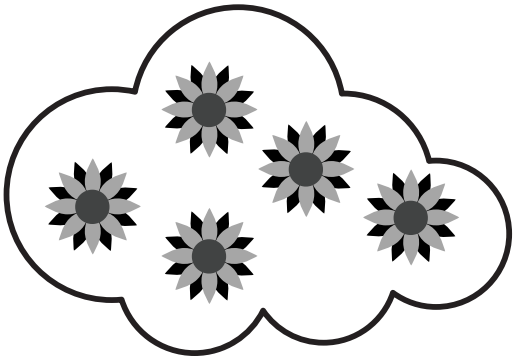

☐

6

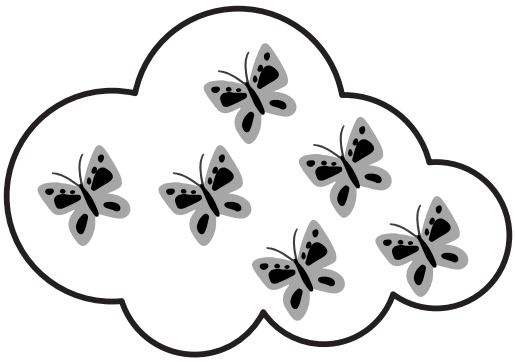

☑

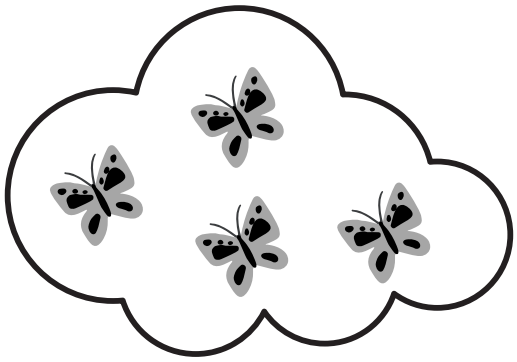

☐

7

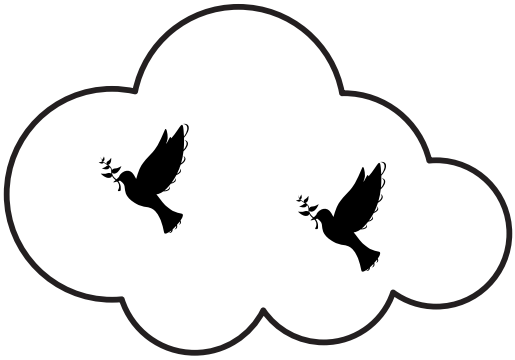

☐

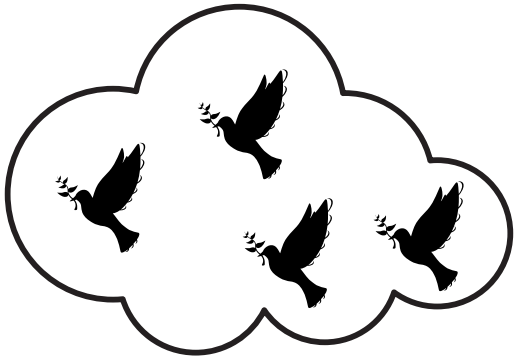

☑