NAME _____ DATE _____

More or Less

- Directions:

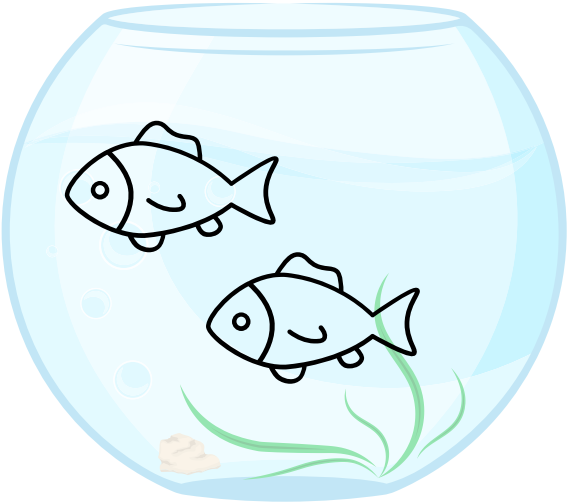

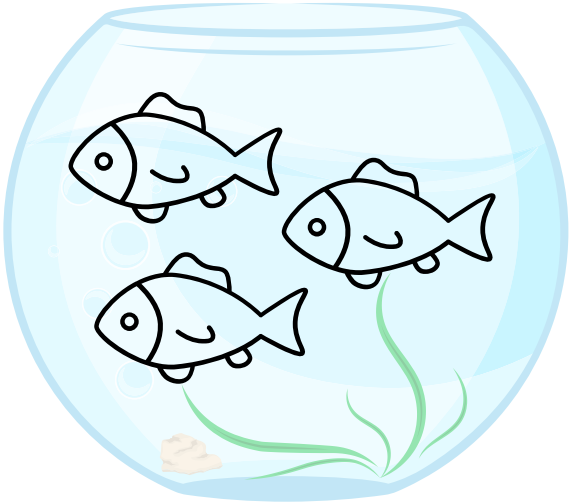

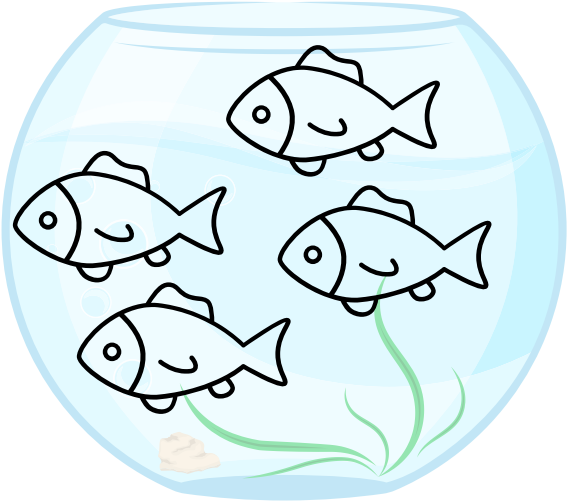

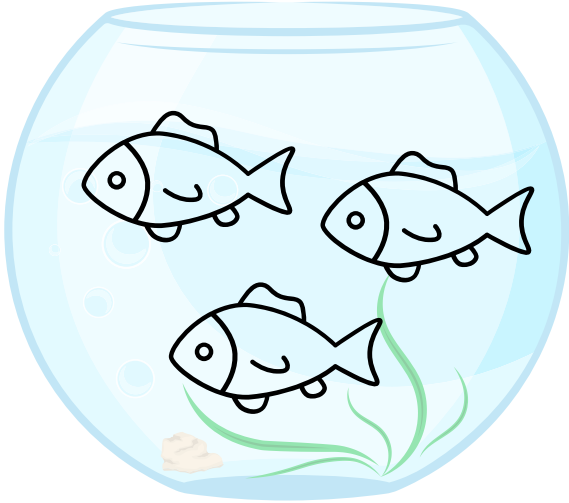

- Count the fish in the fishbowls.
- If **less** colour them.

Answer key

More or Less

- Directions:

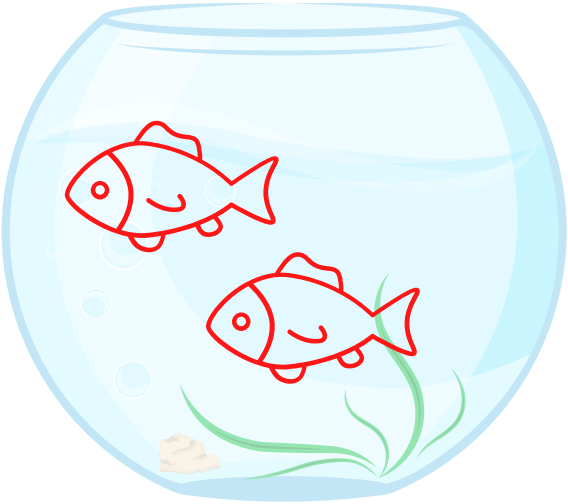

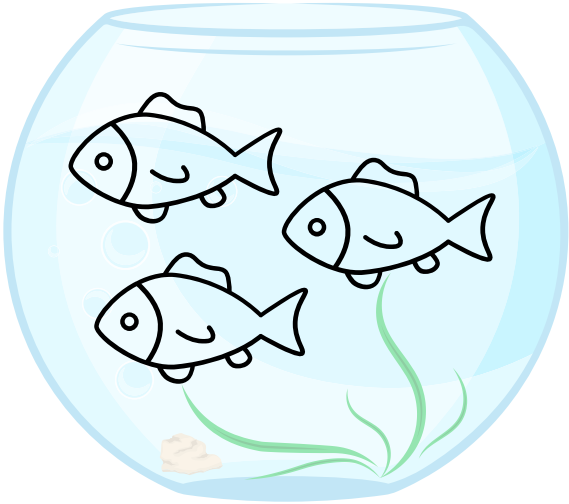

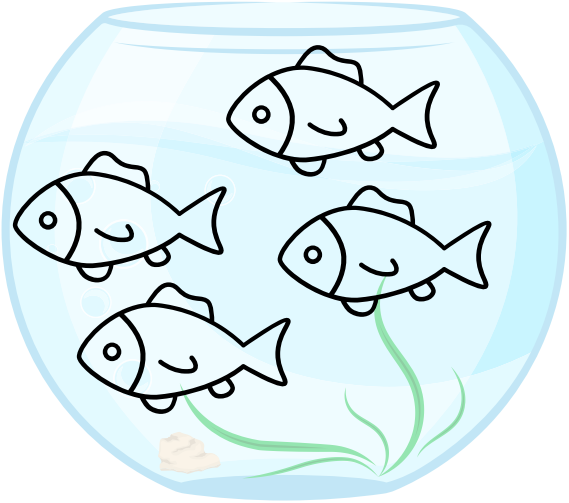

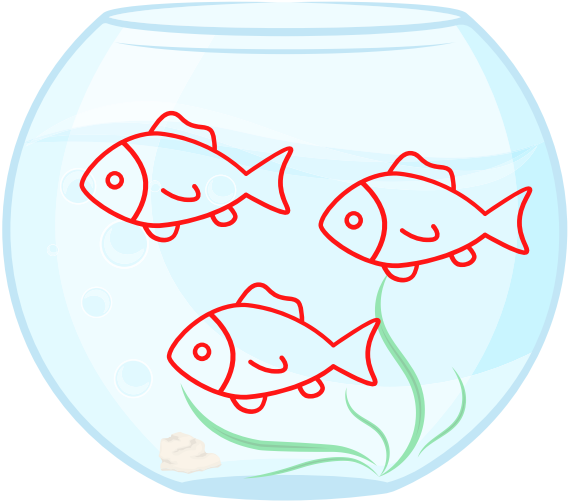

- Count the fish in the fishbowls.
- If **less** colour them.