Name:_____ Date:_____

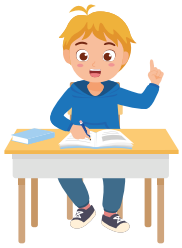

Area of a Rectangle

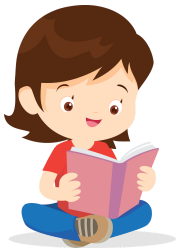

Direction: Find the area of each rectangle.

5m

12m

Area =

8m

4m

Area =

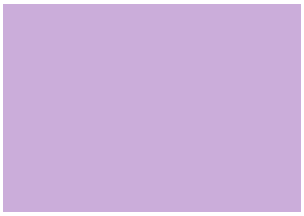

7 cm

11 cm

Area =

10cm

3 cm

Area =

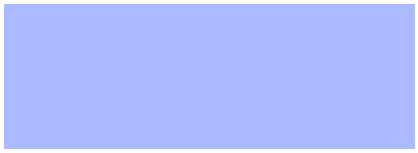

3 m

9 m

Area =

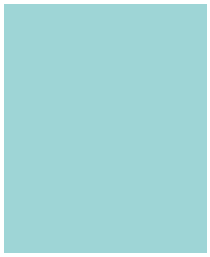

5 m

4 m

Area =

Answer key

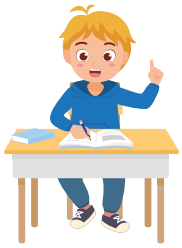

Area of a Rectangle

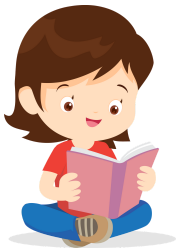

Direction: Find the area of each rectangle.

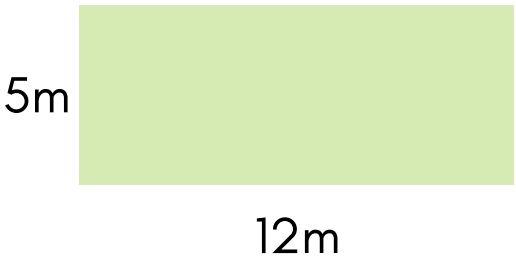

Area = 60 m^2

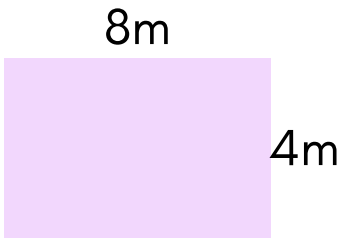

Area = 32 m^2

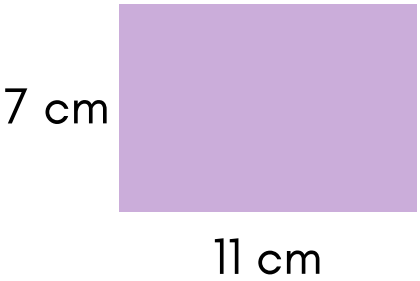

Area = 77cm^2

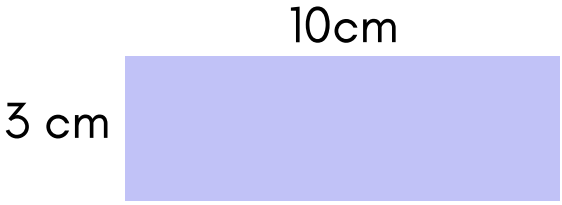

Area = 30 cm^2

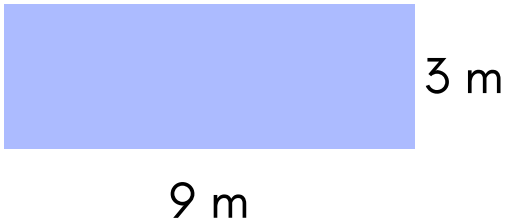

Area = 27 m^2

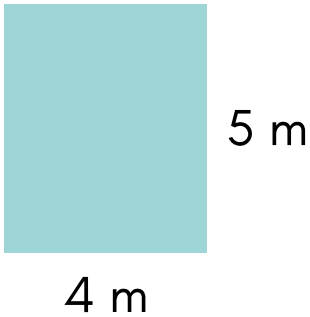

Area = 20 m^2