Name:_____ Date:_____

COORDINATE PLANE

Direction:

For each flower, write down its coordinates

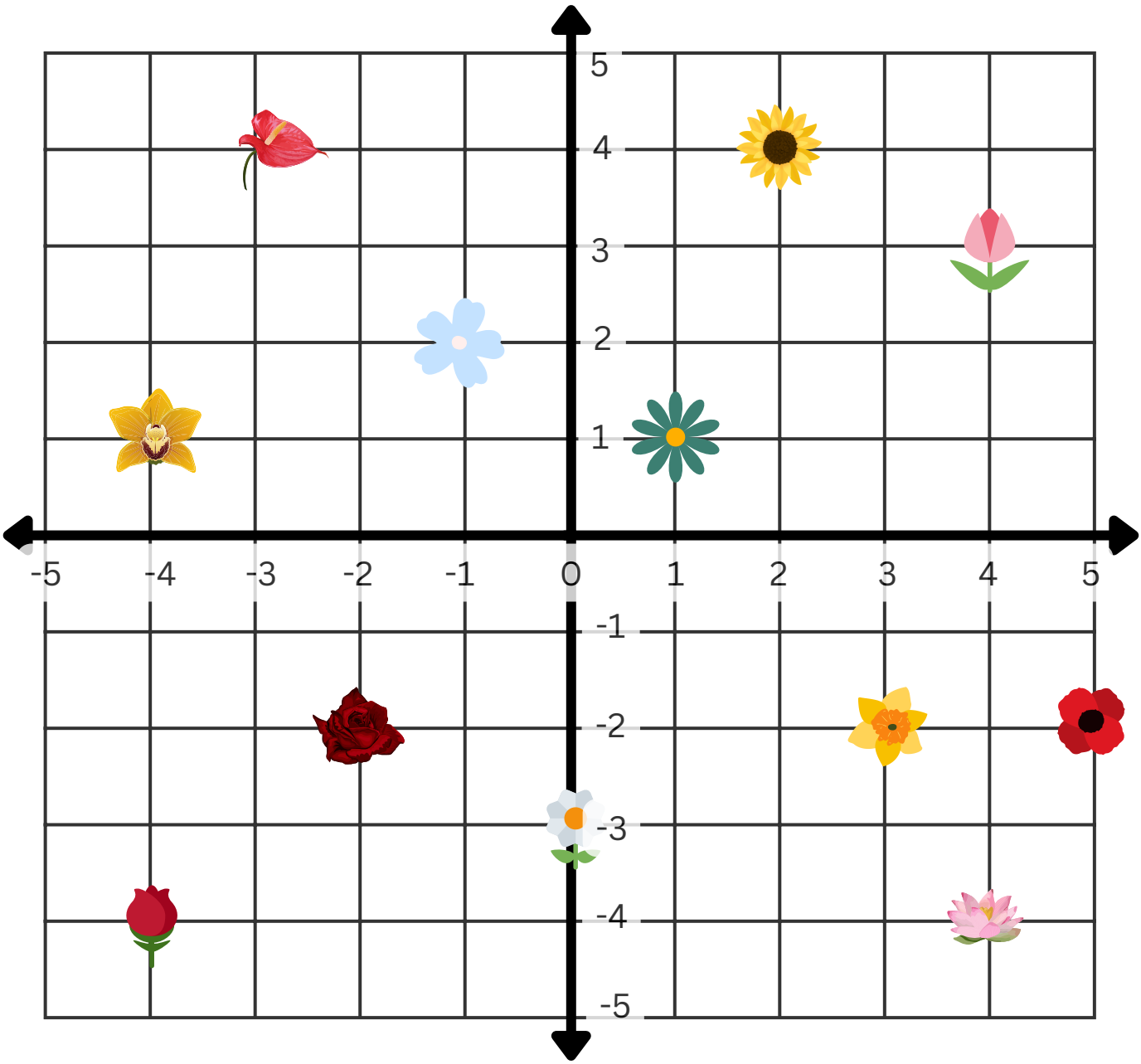

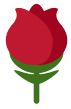
(__ , __)
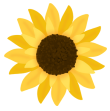
(__ , __)
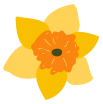
(__ , __)
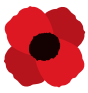
(__ , __)

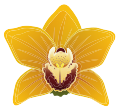
(__ , __)
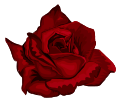
(__ , __)
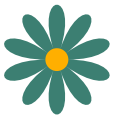
(__ , __)
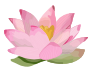
(__ , __)

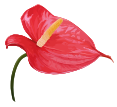
(__ , __)

(__ , __)
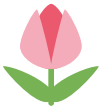
(__ , __)
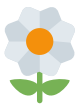
(__ , __)

Answer key

COORDINATE PLANE

Direction:

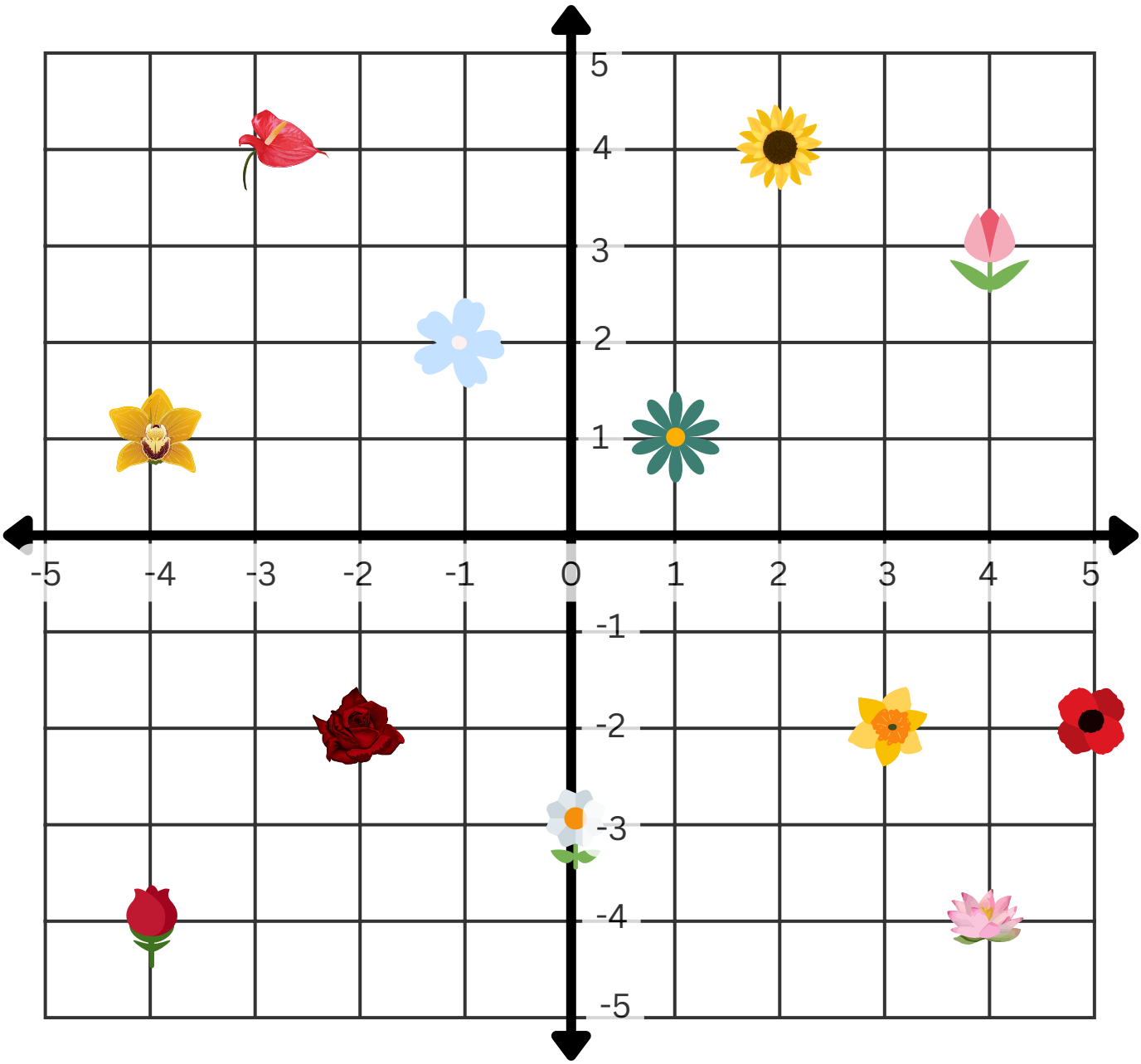

For each flower, write down its coordinates

(-4 , -4) (2 , 4) (3 , -2) (5 , -2)

(-4 , 1) (-2 , -2) (1 , 1) (4 , -4)

(-3 , 4) (-1 , 2) (4 , 3) (0 , -3)