Name: _____ Date: _____

Telling Time to the Quarter Hour

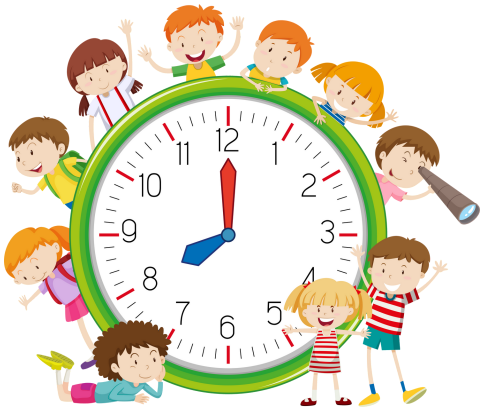

Direction:

Complete the table.

Analog Clock	Digital time	In words
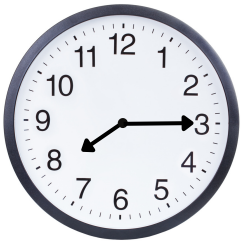	8:15	Quater past eight
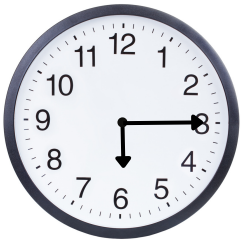	_____	_____
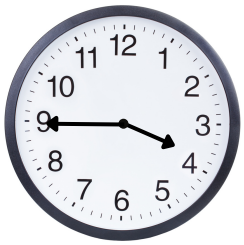	_____	_____
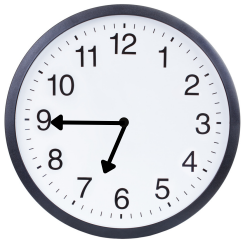	_____	_____
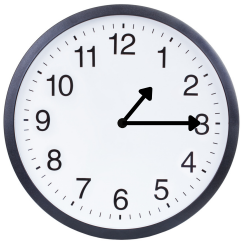	_____	_____

Answer key

Telling Time to the Quarter Hour

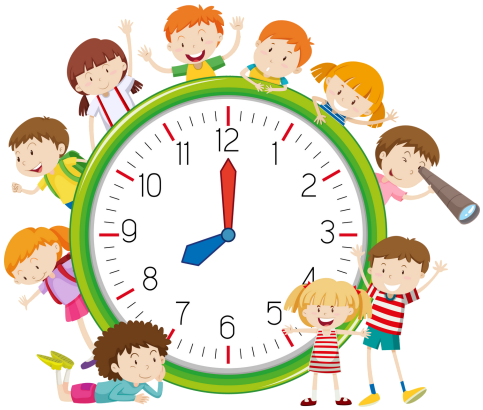

Direction:

Complete the table.

Analog Clock	Digital time	In words
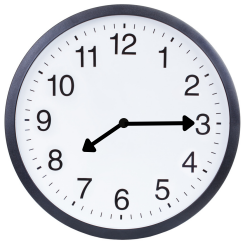	8:15	Quater past eight
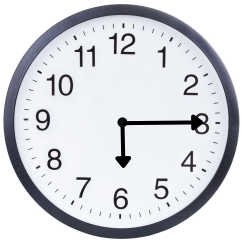	6:15	Quater past six
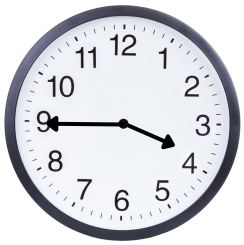	3:45	Quater to four
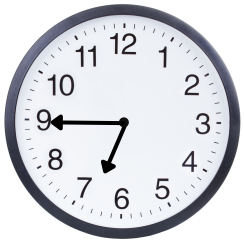	6:45	Quater to seven
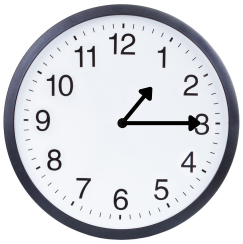	1:15	Quater past one