WHAT IS PI WORKSHEETS

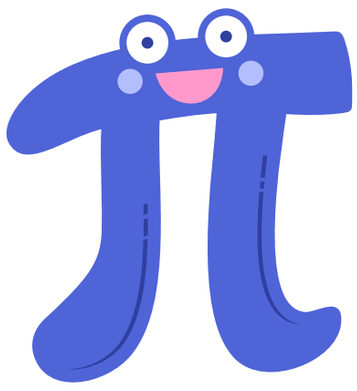

Name :

Date :

What is pi?

The distance around the outside of a circle is the circumference.
The distance across the circle (through the circle) is the diameter.

Pi is the relationship between the circumferences and the diameter of a circle.

Measure the diameter and circumferences of each circle and write them down (use a piece of string to measure the circumferences). Then for each circle, calculate c+d, c-d, c*d, and c:d. Determine which formula gives the same answer for each circle - that is the formula for pi.

Circle	circumference (c)	diameter (d)	c+d	c-d	cxd	c:d
1						
2						
3						

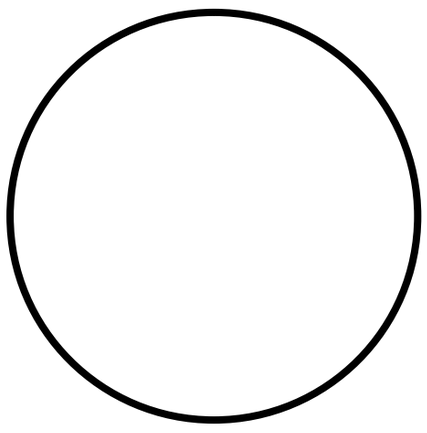

Circle 1

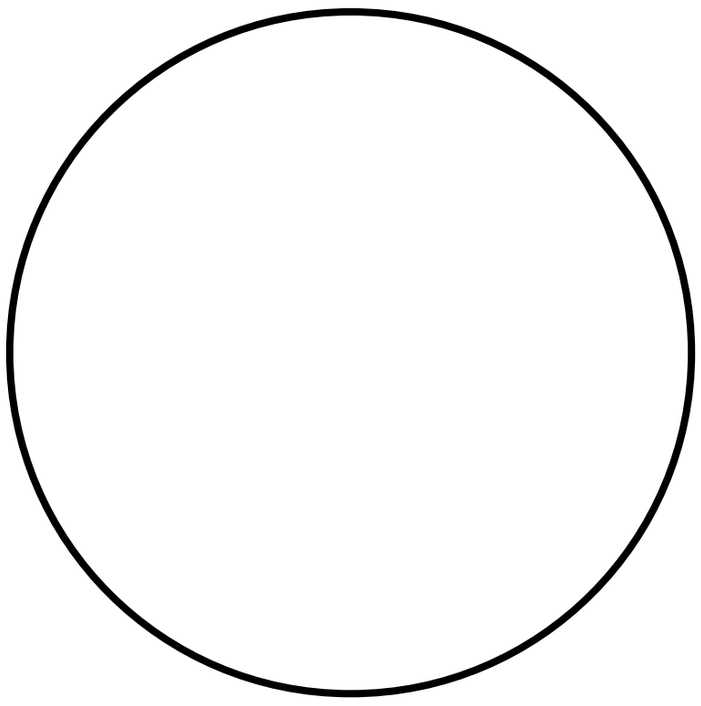

Circle 2

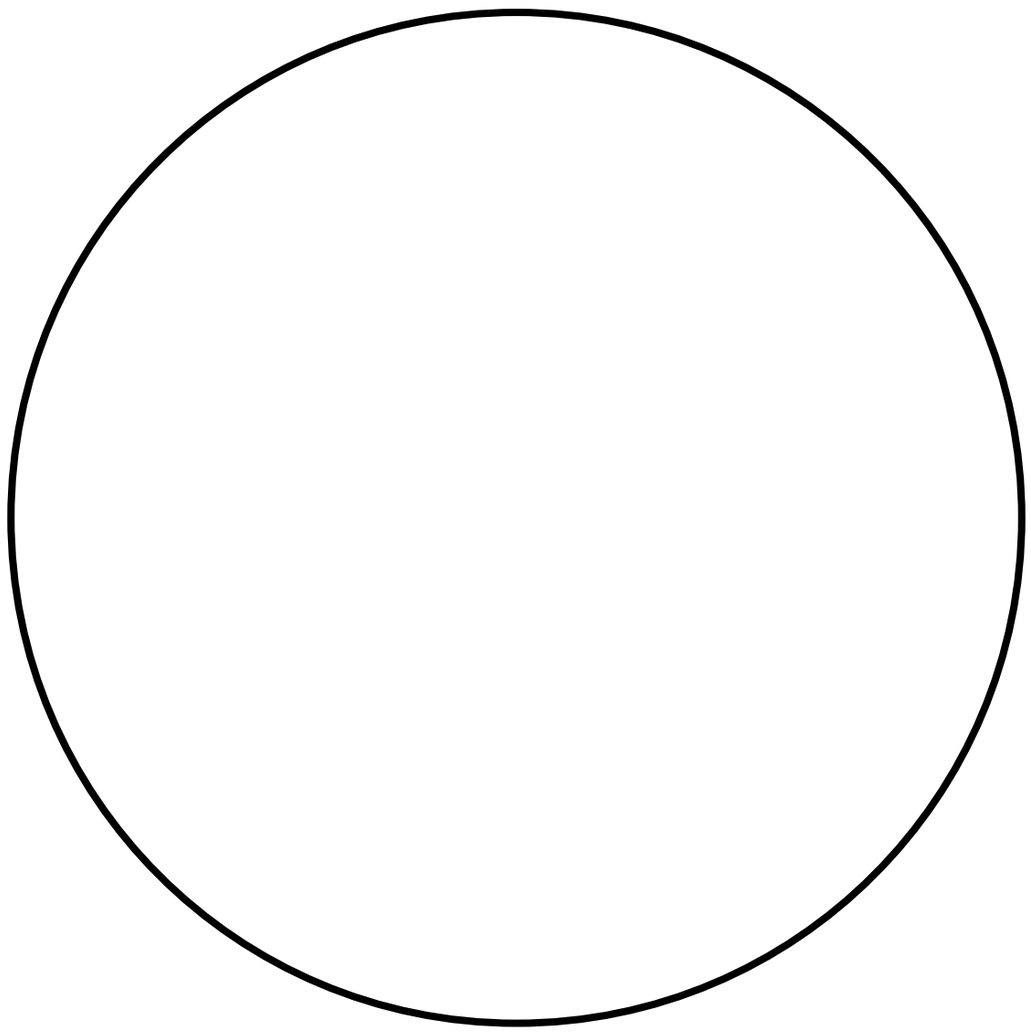

Circle 3

Answer Key

WHAT IS PI WORKSHEETS

What is pi?

The distance around the outside of a circle is the circumference.
The distance across the circle (through the circle) is the diameter.

Pi is the relationship between the circumferences and the diameter of a circle.

Measure the diameter and circumferences of each circle and write them down (use a piece of string to measure the circumferences). Then for each circle, calculate c+d, c-d, c*d, and c:d. Determine which formula gives the same answer for each circle - that is the formula for pi.

Circle	circumference (c)	diameter (d)	c+d	c-d	cxd	c:d
1	15.7	5	20.7	10.7	78.5	3.14
2	31.4	10	41.4	21.4	314	3.14
3	47.1	15	62.1	32.1	706.5	3.14

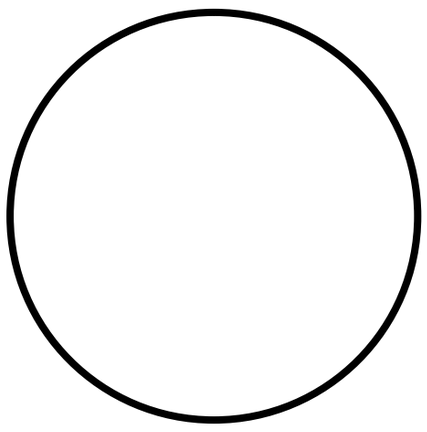

Circle 1

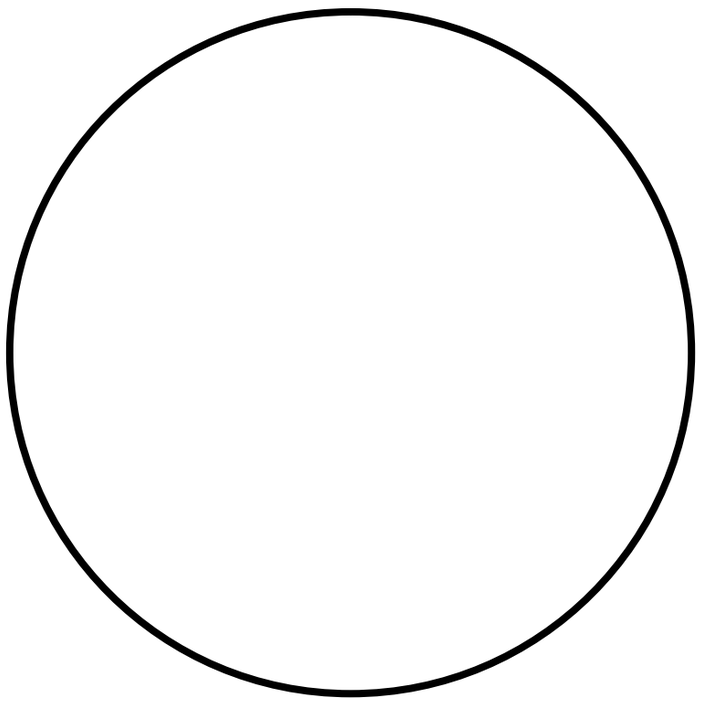

Circle 2

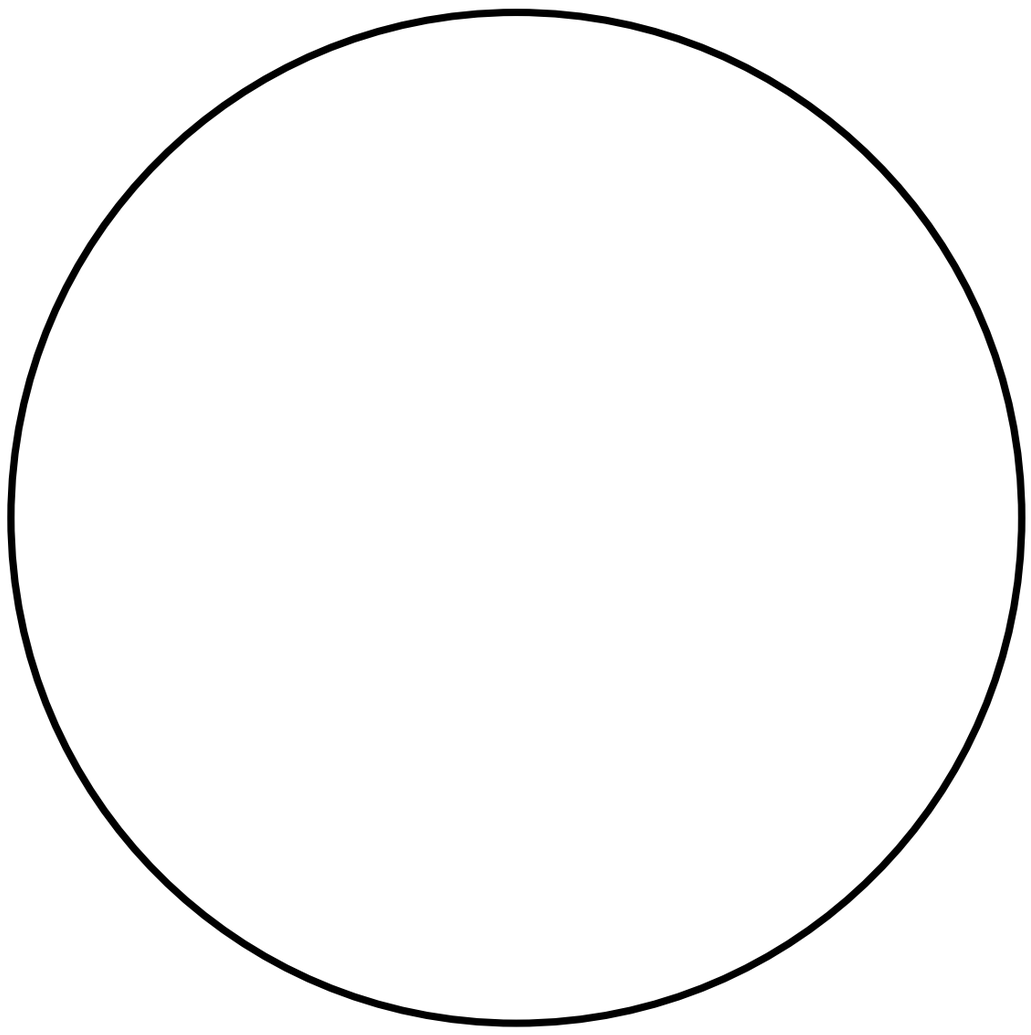

Circle 3